INTERVALS

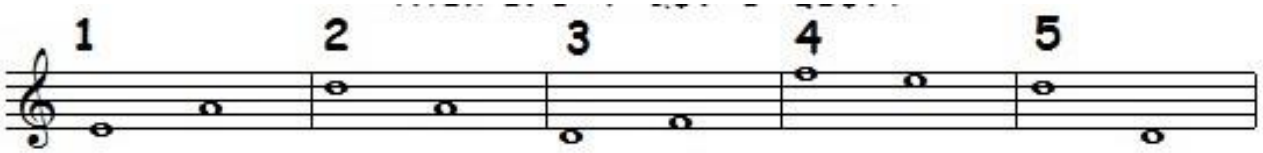

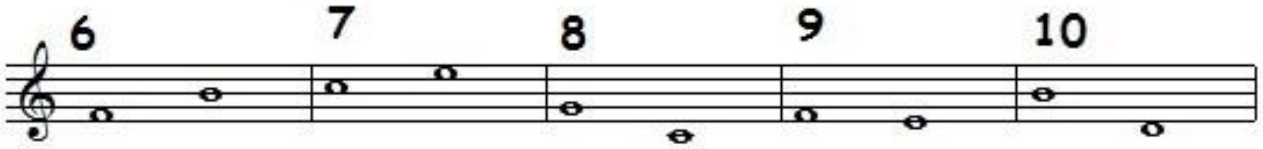

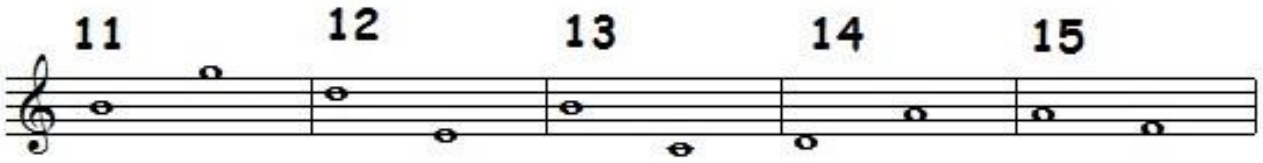

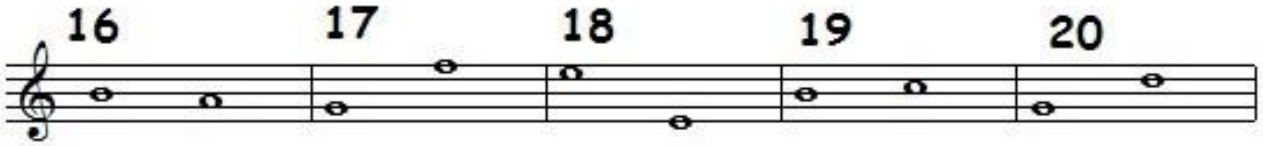

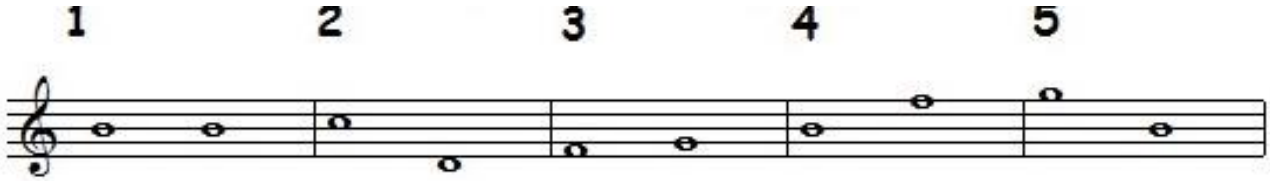

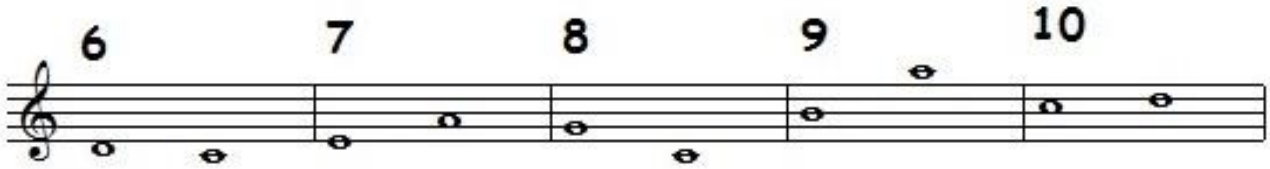

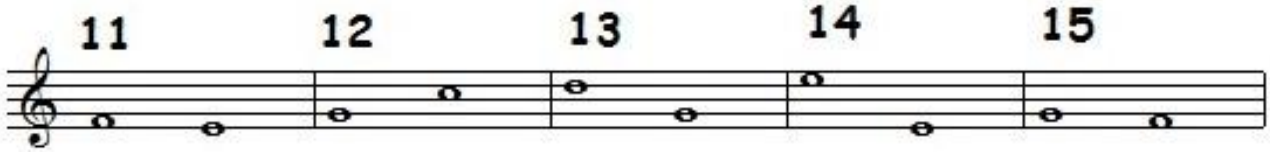

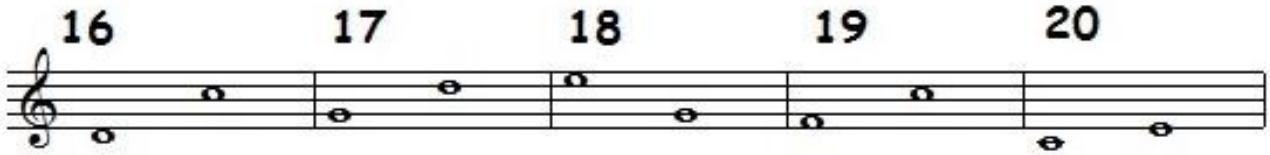

Classify the following intervals according to their:

- Distance (number)
- Direction (ascending or descending)